TEORIA

1.

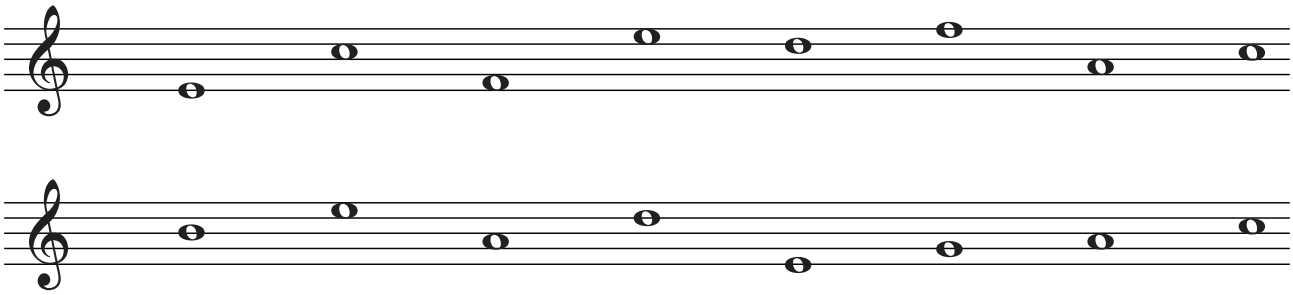

Escriure el nom de les notes:

2.

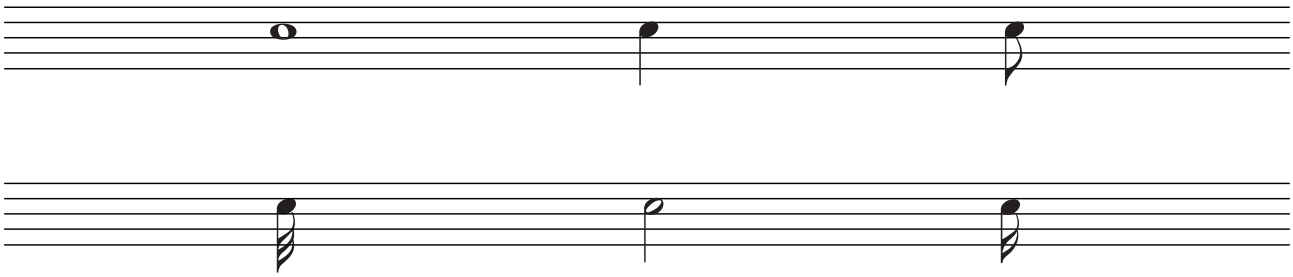

Escriure el nom de les figures:

3.

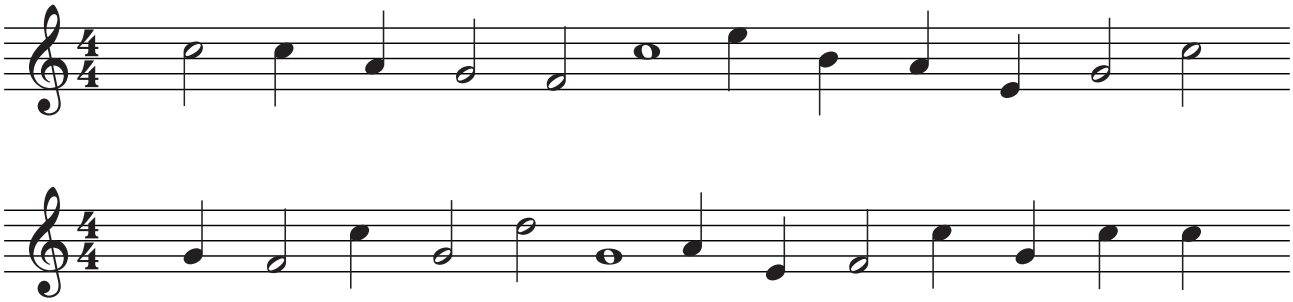

Escriure les línies divisòries:

1. Escriure les notes:

MI DO SOL FA RE LA

SOL RE MI SI FA DO

2. Escriure els silencis de:

Blanca Negra Semicorxera

Rodona Corxera Fusa

3. Escriure les figures:

Negra Rodona Corxera

Fusa Blanca Semifusa

1.

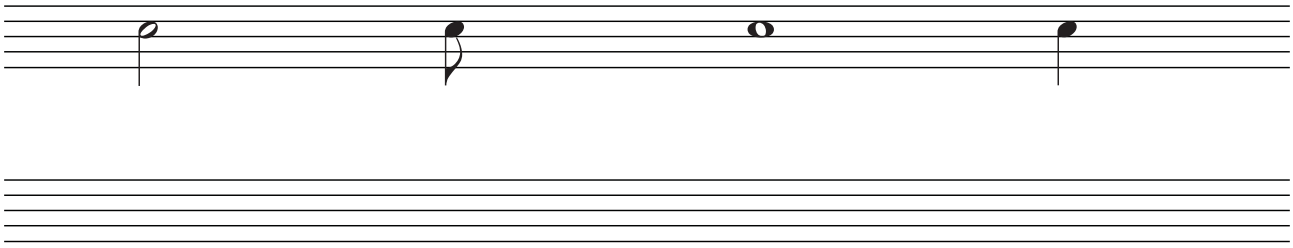

Escriure els silencis corresponents a les figures:

2.

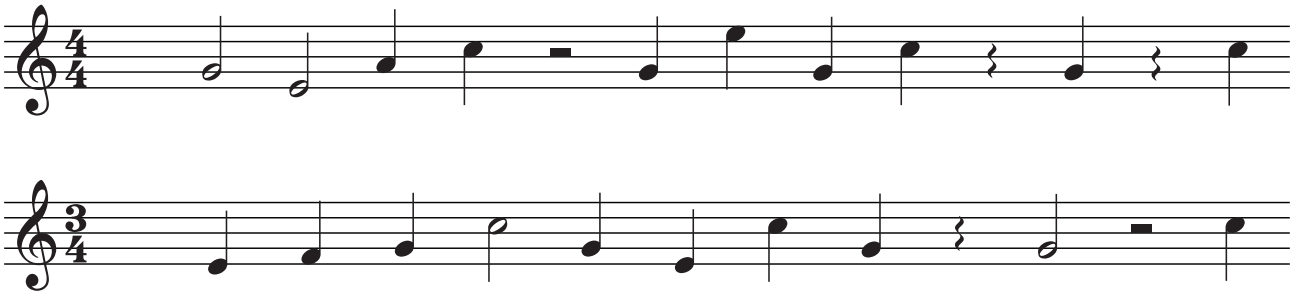

Escriure les linies divisòries:

3.

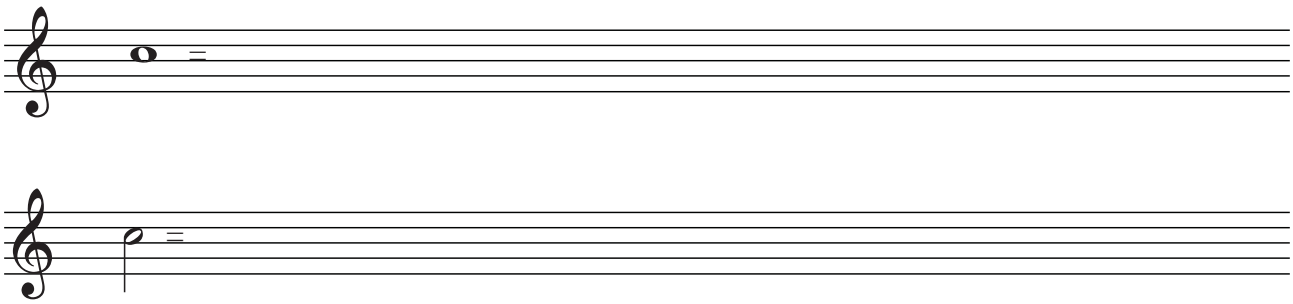

Equivalència fins a les semicorxeres:

4. Escriure les notes:

FA RE MI DO SOL

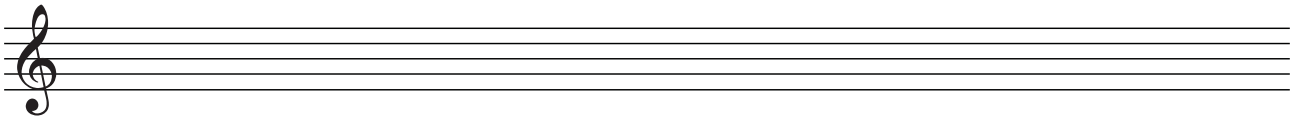

SI MI LA RE DO

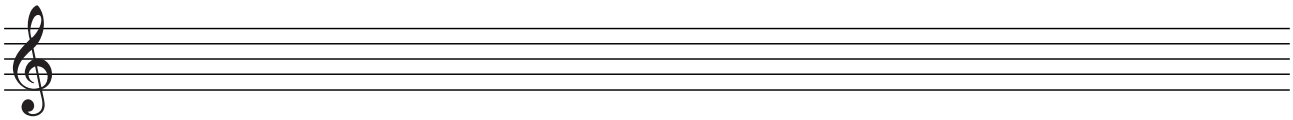

1.

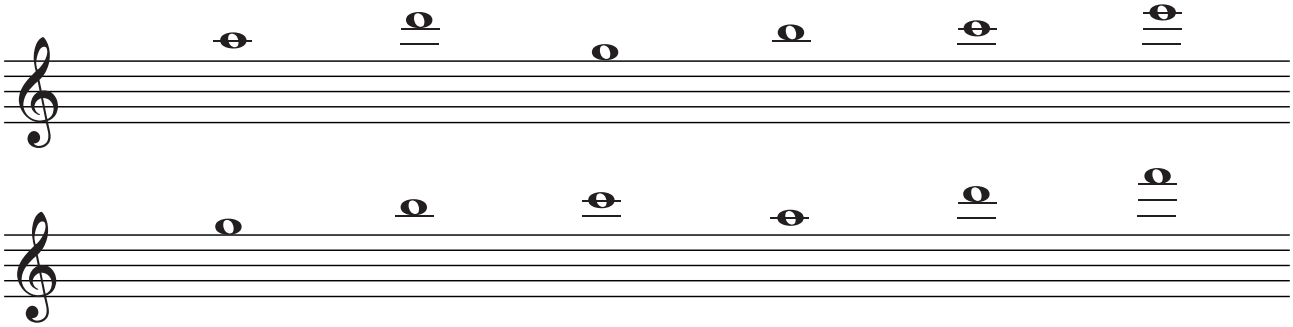

Notes addicionals superiors:

2. Escriure les figures i notes correctament:

LA NEGRA SOL RODONA FA BLANCA

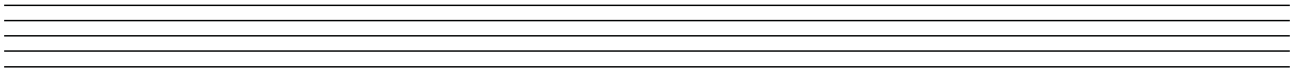

RE-SOL CORXERES SI NEGRA DO CORXERA

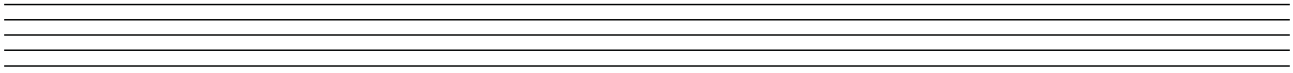

3. Escriure els silencis de:

NEGRA RODONA CORXERA

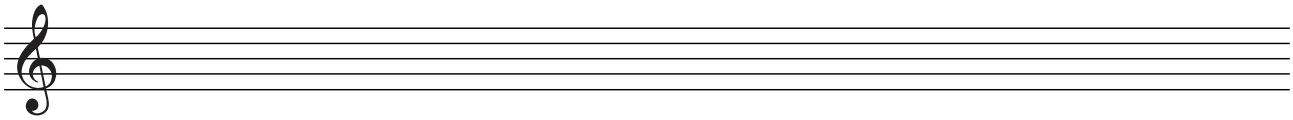

BLANCA FUSA SEMICORXERA

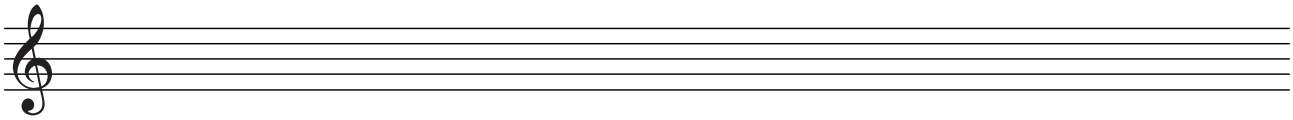

4.

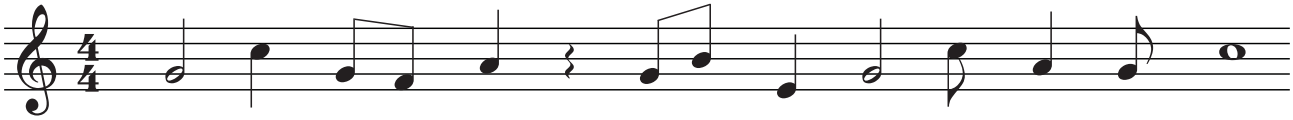

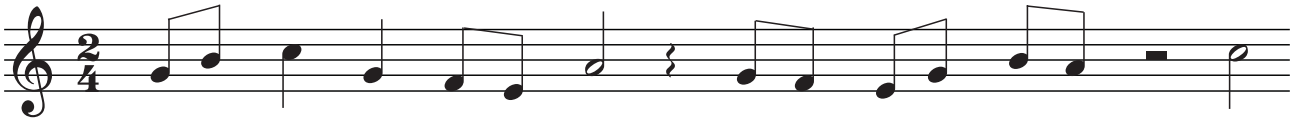

Escriure les linies divisòries:

1.

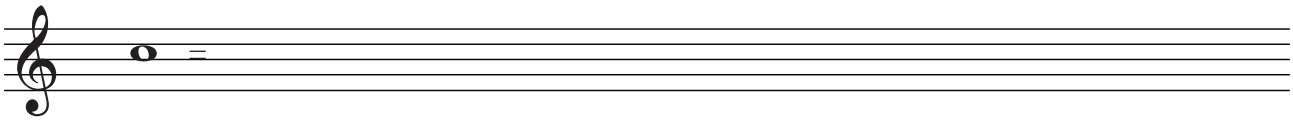

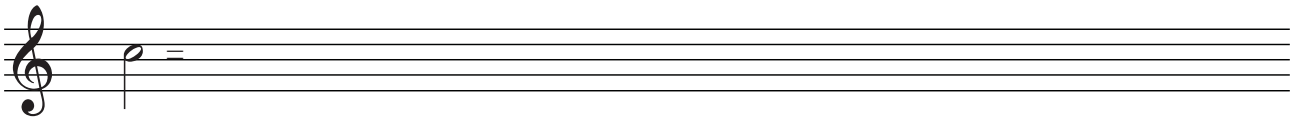

Equivalència fins a les semifuses:

2.

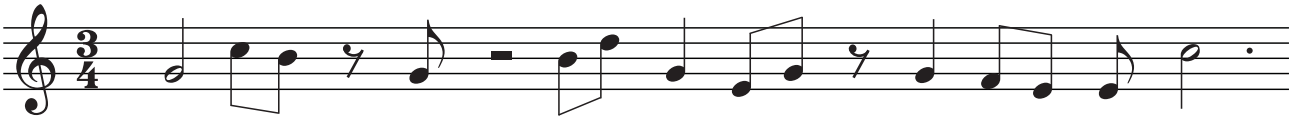

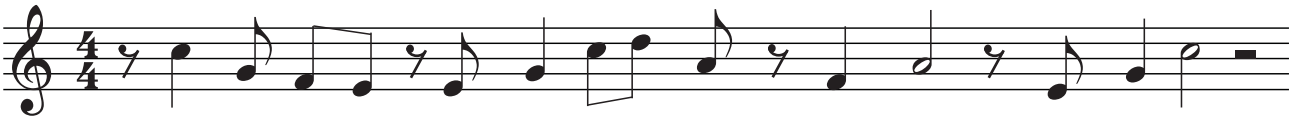

Escriure les linies divisòries:

3.

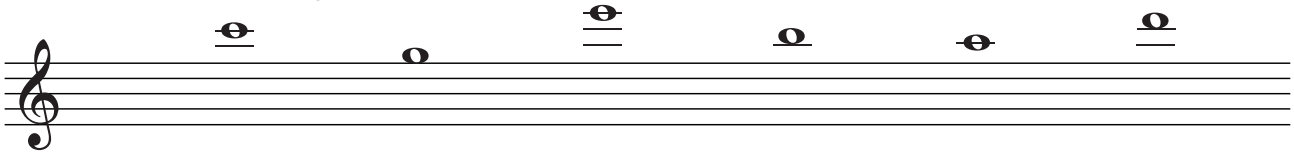

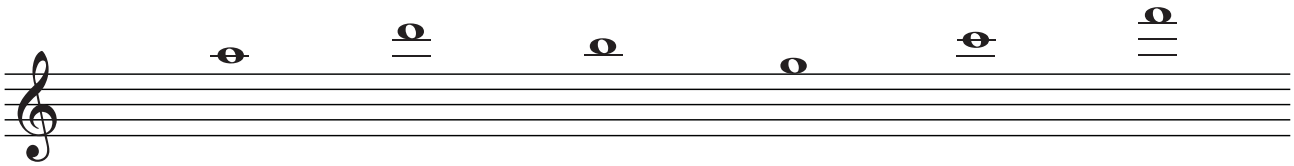

Notes addicionals superiors:

4.

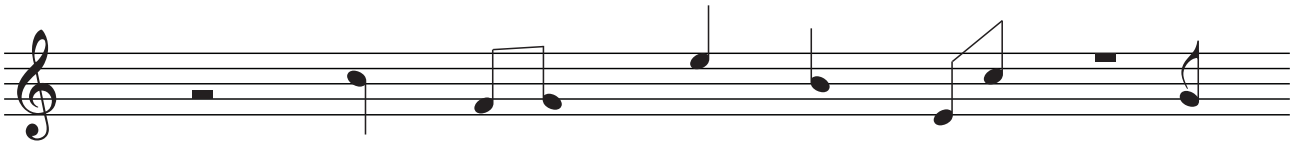

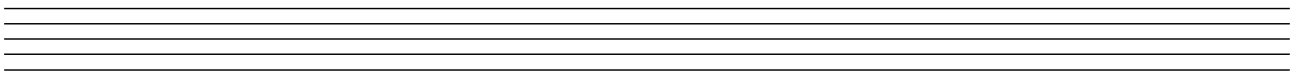

Escriure correctament:

1.

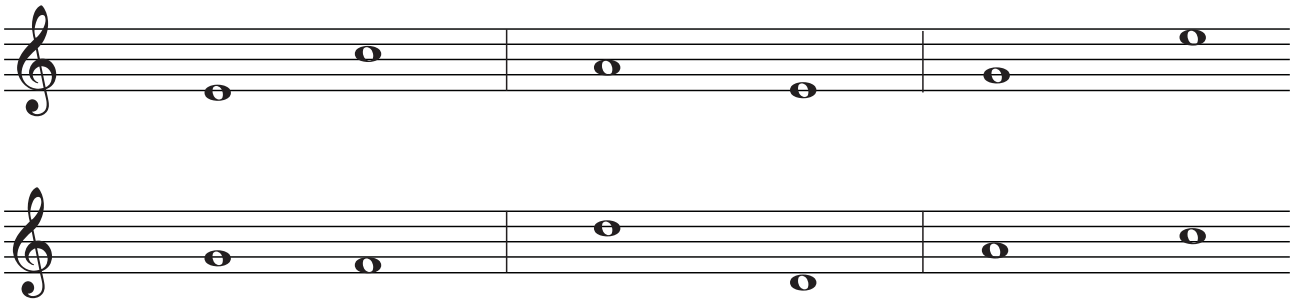

Intervals:

2. Escriure els silencis de:

BLANCA SEMIFUSA RODONA

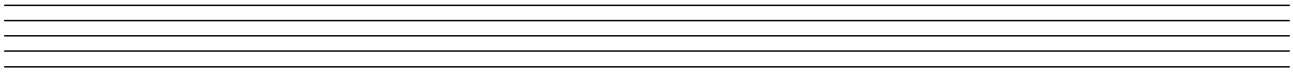

SEMICORXERA NEGRA CORXERA

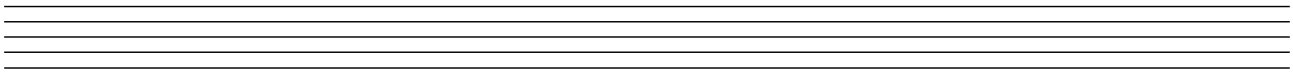

3.

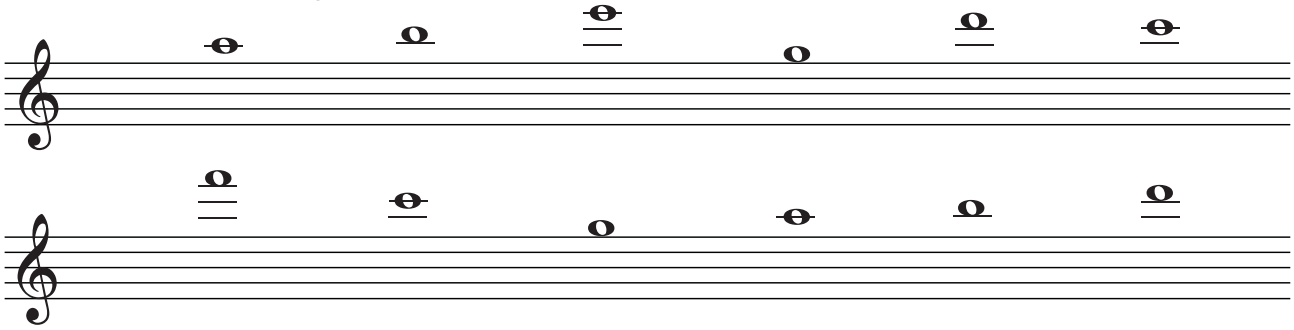

Notes addicionals superiors:

4.

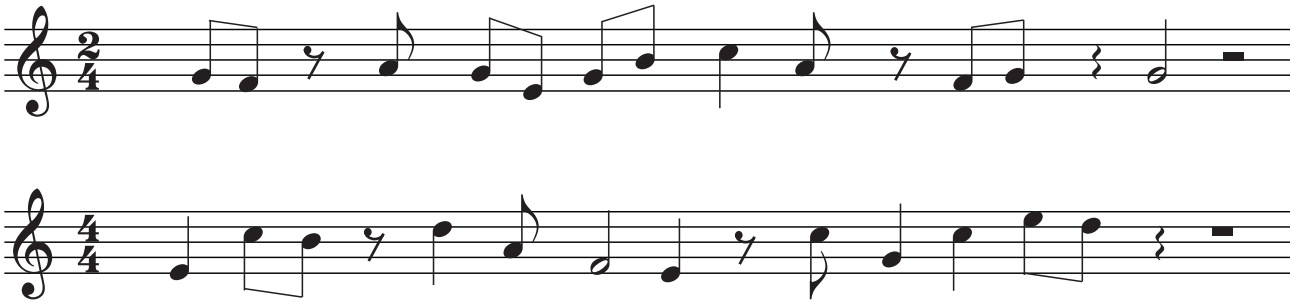

Escriure les línies divisòries:

1.

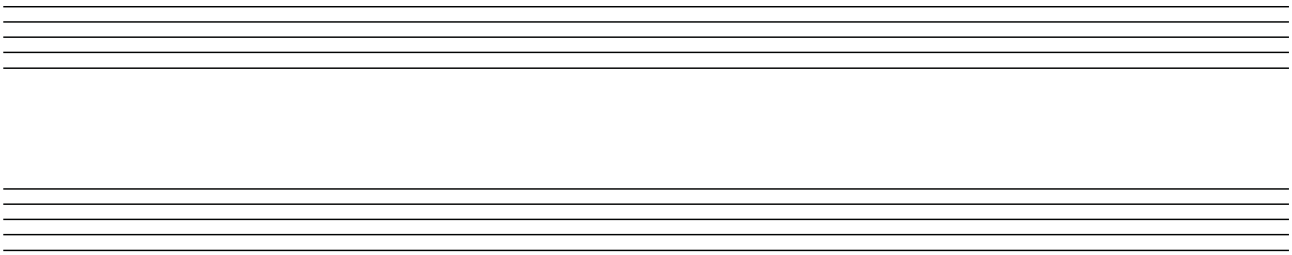

Omplir el compàs $\frac{4}{4}$ amb 6 i 7 figures:

2.

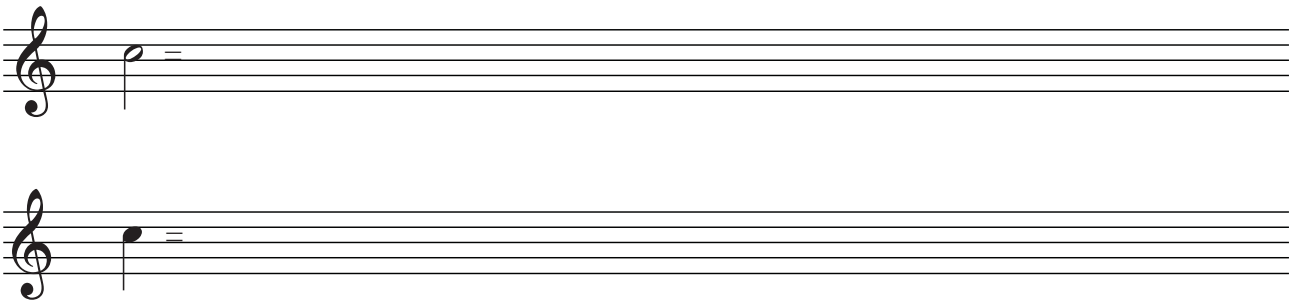

Equivalència fins a les semifuses:

3.

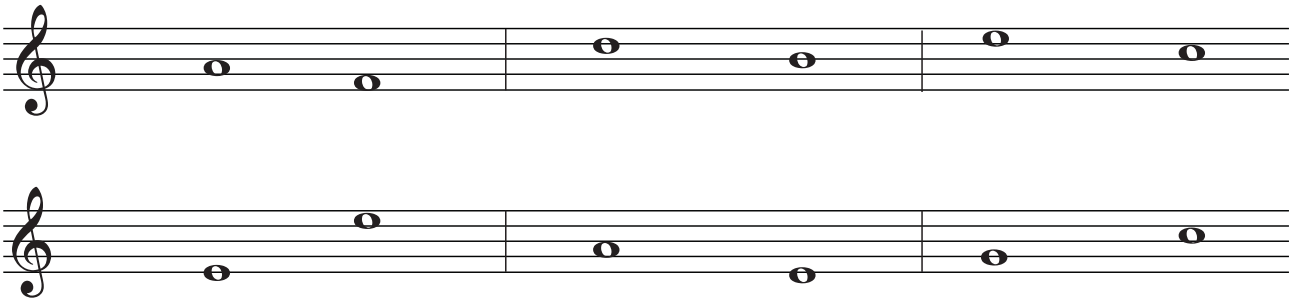

Intervals:

4.

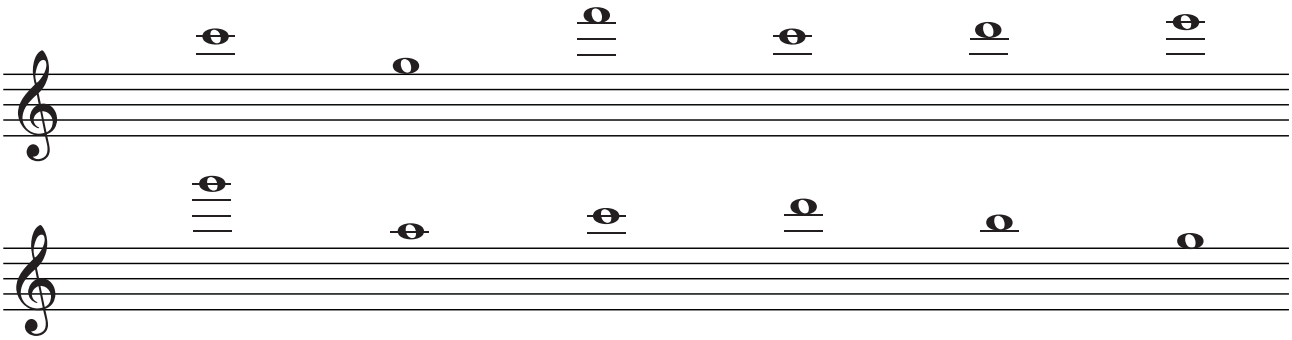

Notes addicionals superiors:

1. Escriure correctament:

LA-DO CORXERES MI BLANCA SOL NEGRA

FA RODONA SI-SOL CORXERES LA SEMICORXERA

2.

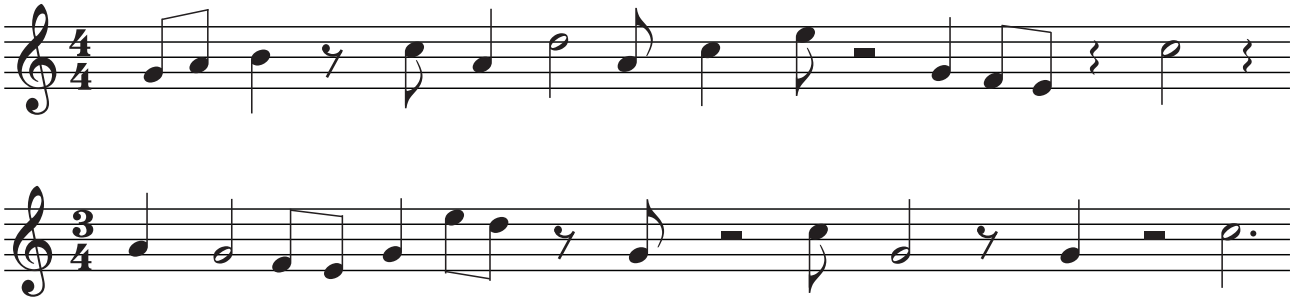

Escriure les línies divisòries:

3. Omplir el compàs $\frac{4}{4}$ amb 8 i 9 figures:

4.

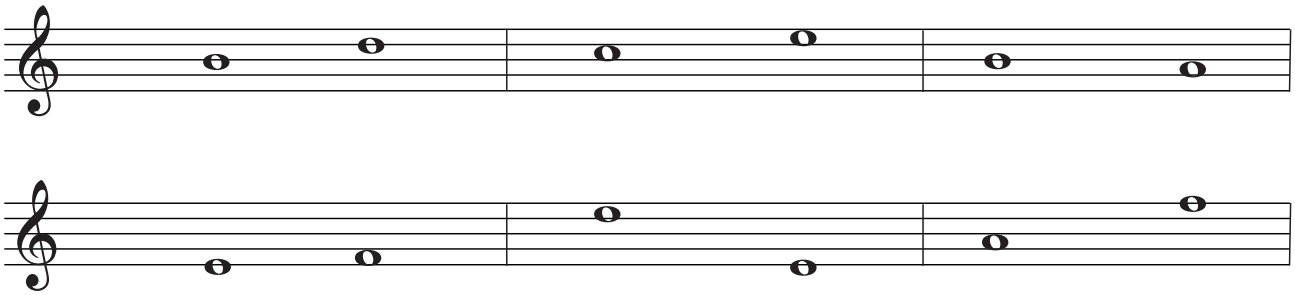

Intervals:

1.

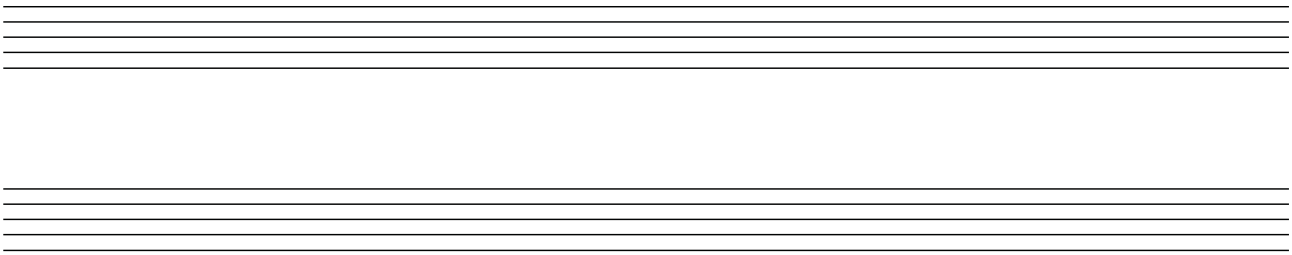

Omplir el compàs $\frac{3}{4}$ amb 7 i 8 figures:

2.

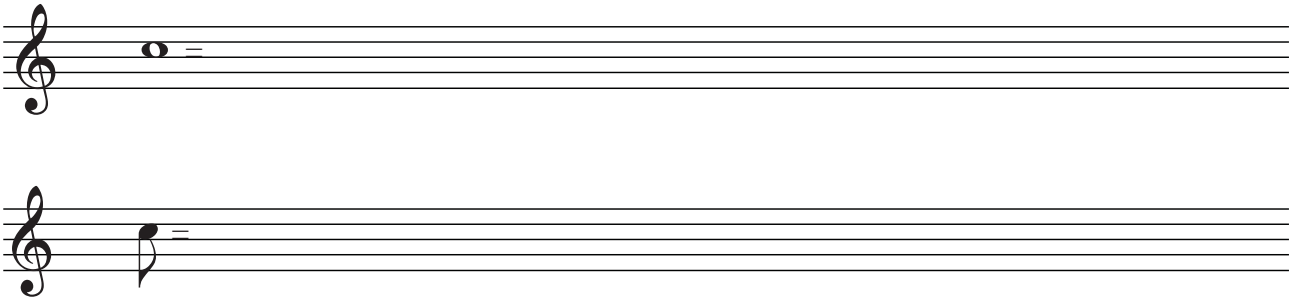

Equivalència fins a les semifuses:

3.

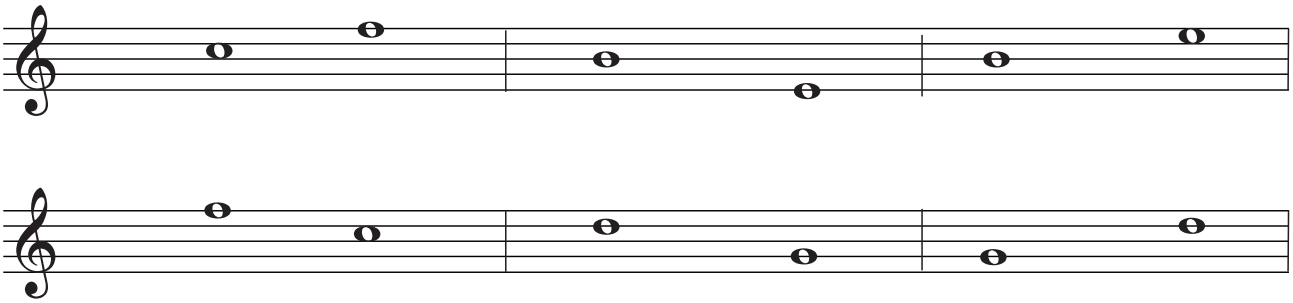

Intervals:

4.

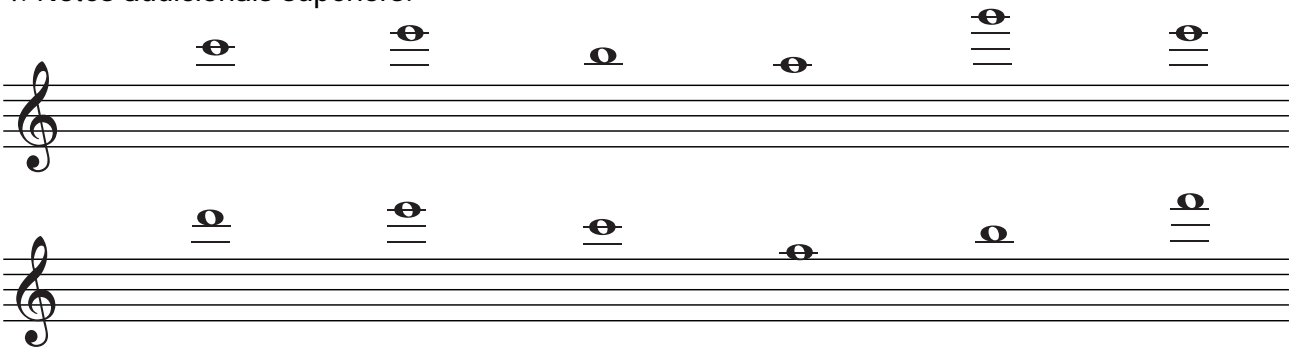

Notes addicionals superiors:

1.

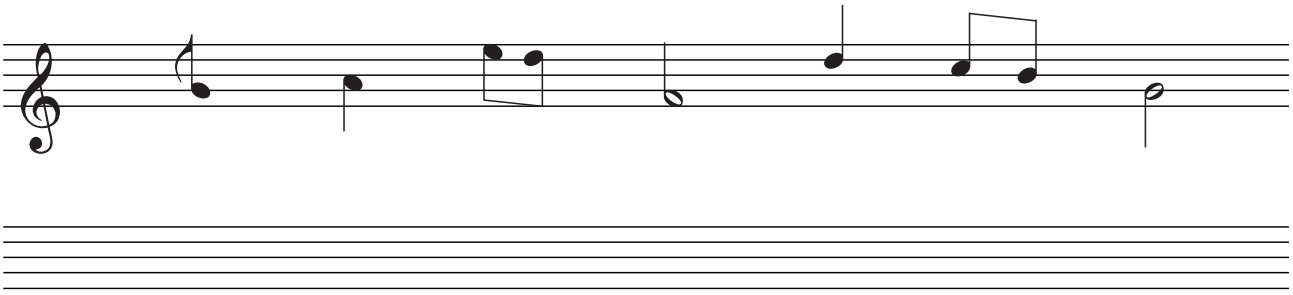

Escriure correctament:

2.

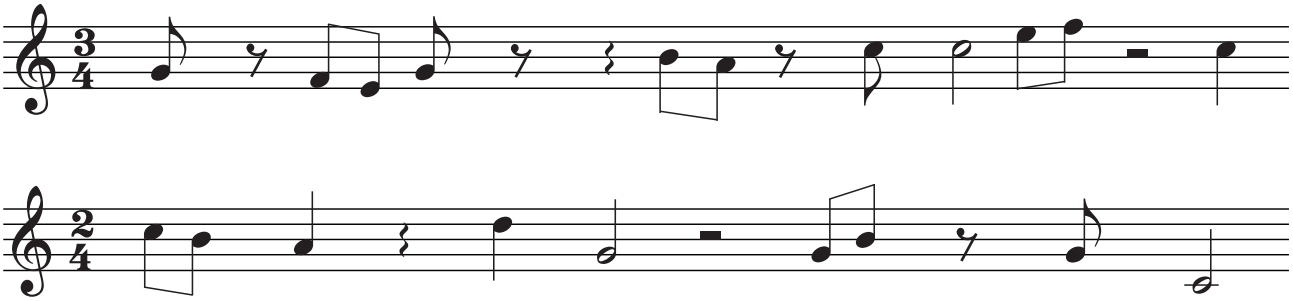

Escriure les línies divisòries:

3.

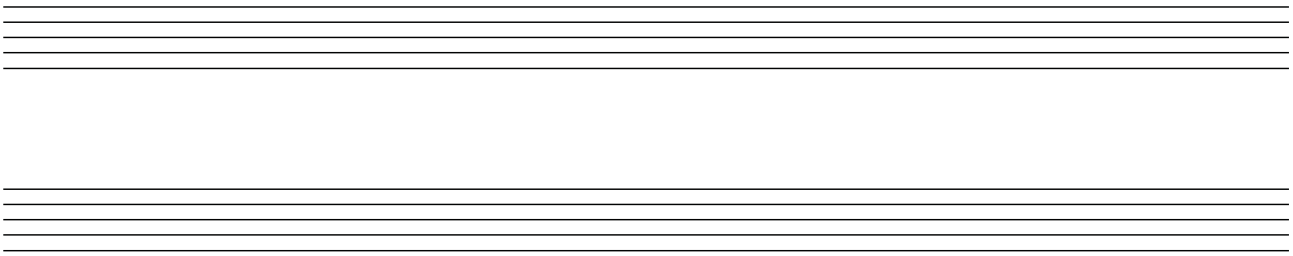

Omplir el compàs $\frac{4}{4}$ amb 10 i 11 figures:

4.

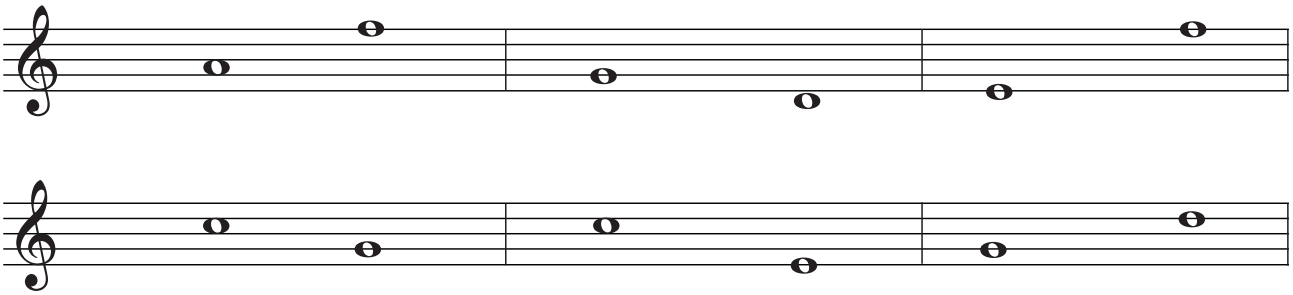

Intervals:

1.

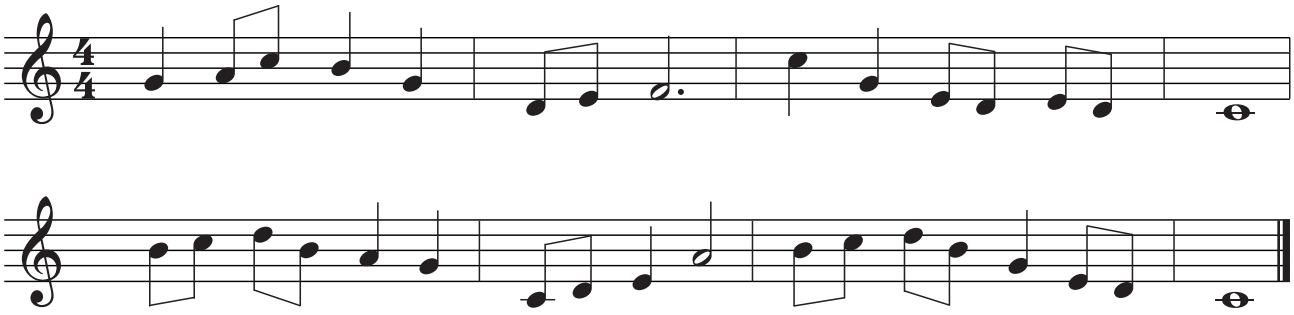

Dividir la melodia en frases i assenyalar si els seus finals són suspensius o conclusius:

2.

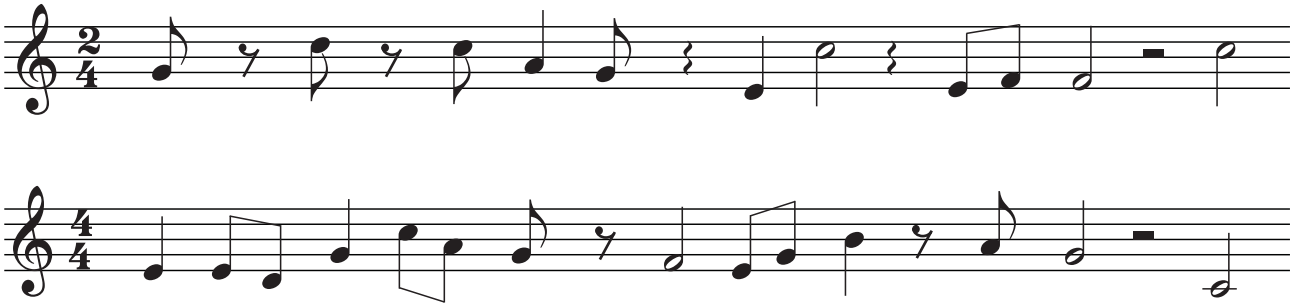

Escriure les línies divisòries:

3.

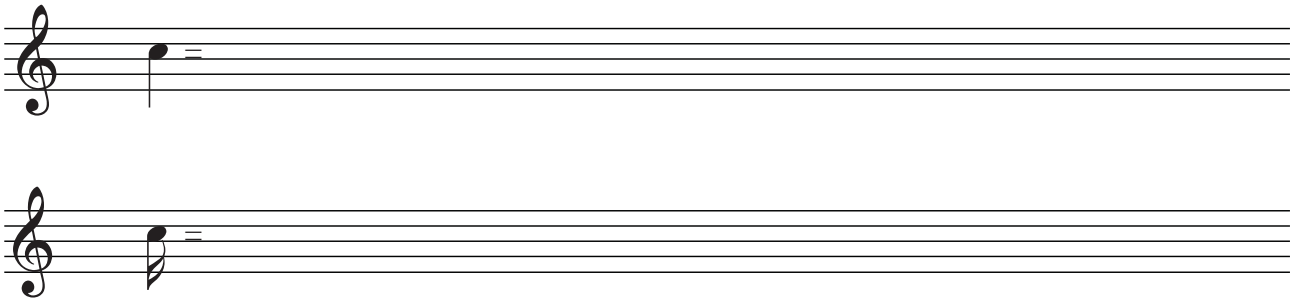

Equivalència fins les semifuses:

4.

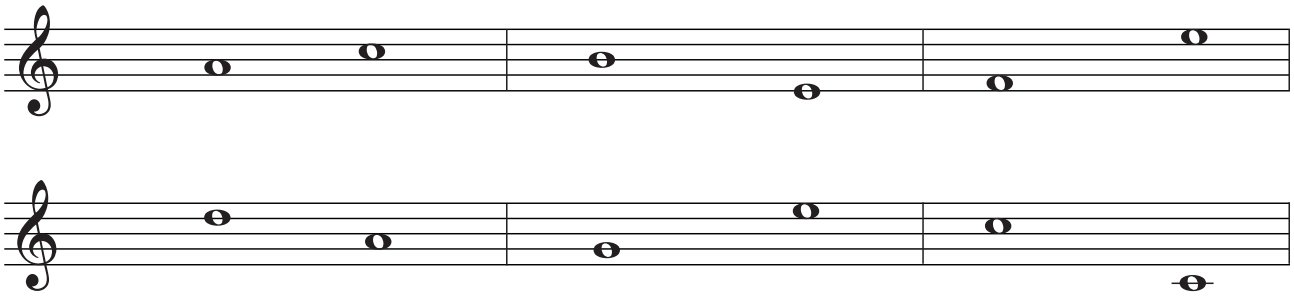

Intervals:

1. Escriure els silencis de:

BLANCA RODONA SEMIFUSA

FUSA SEMICORXERA CORXERA

2.

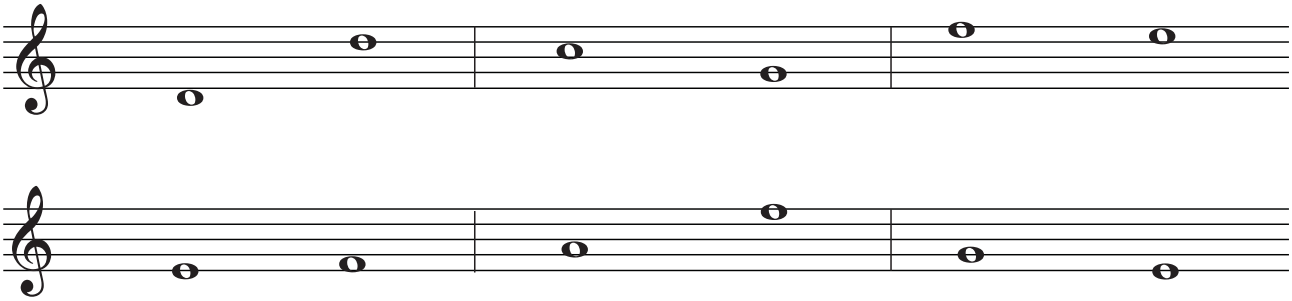

Intervals:

3. Omplir el compàs $\frac{3}{4}$ amb 9 i 10 figures:

4.

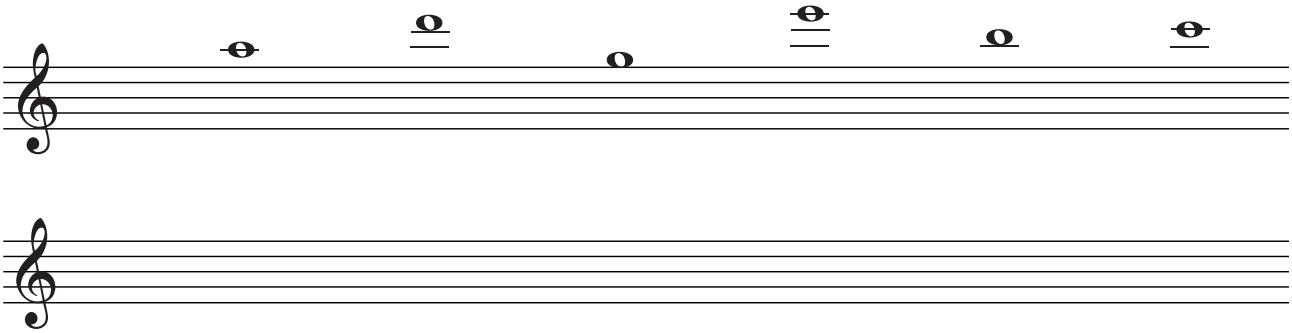

Notes addicionals superiors:

DO SOL FA RE MI DO

1.

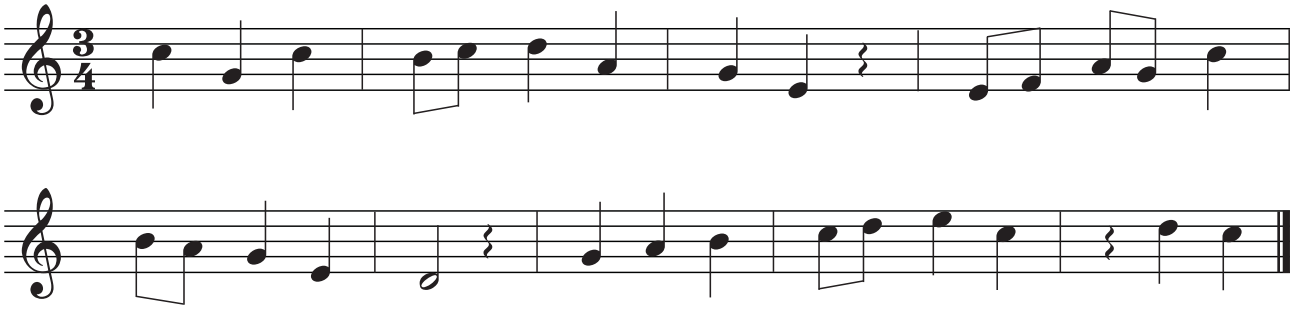

Dividir la melodia en frases i assenyalar si els seus finals són suspensius o conclusius:

2.

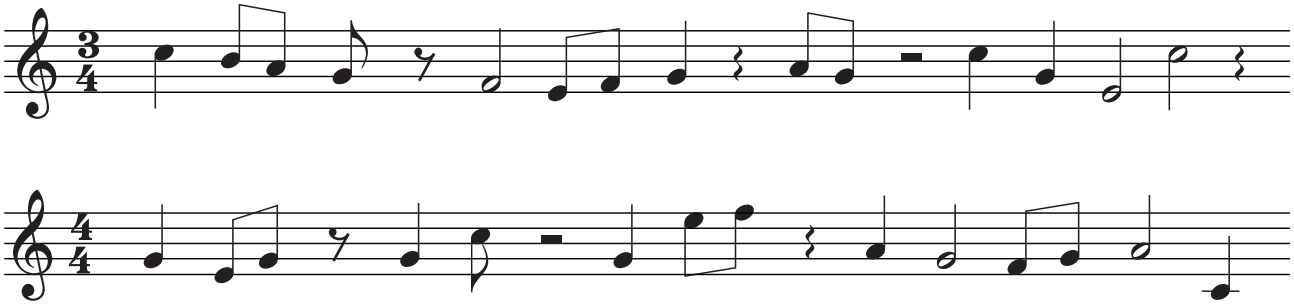

Escriure les línies divisòries:

3.

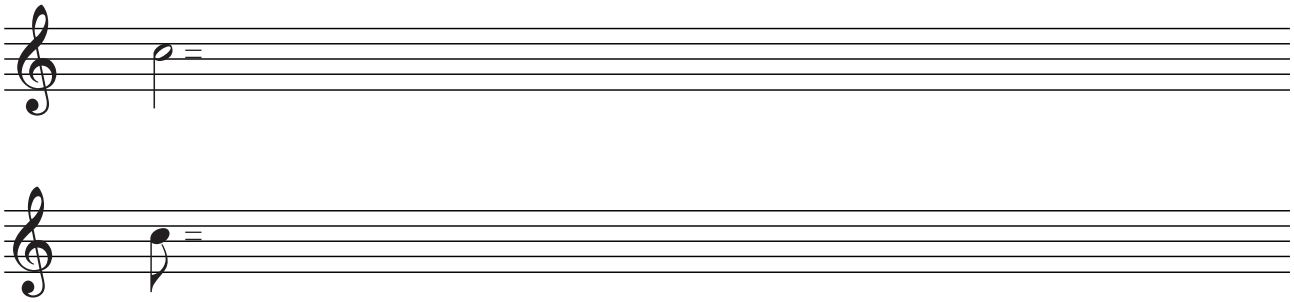

Equivalència fins les semifuses:

4.

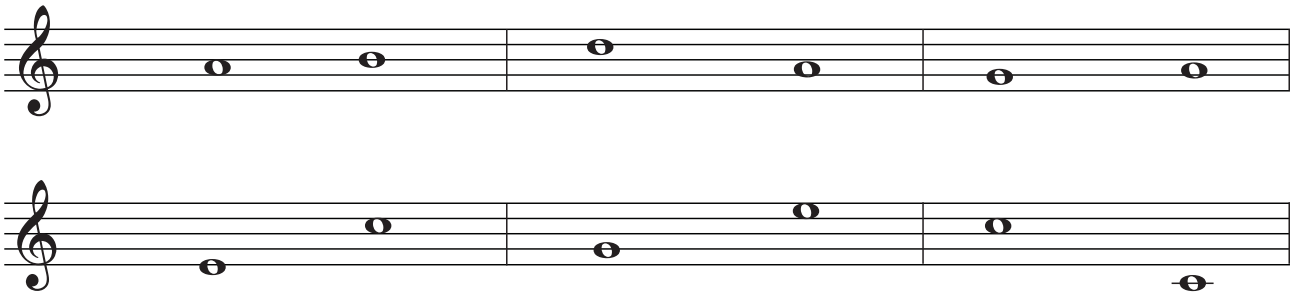

Intervals:

1. Escriure els silencis de:

SEMICORXERA NEGRA CORXERA

BLANCA RODONA FUSA

2.

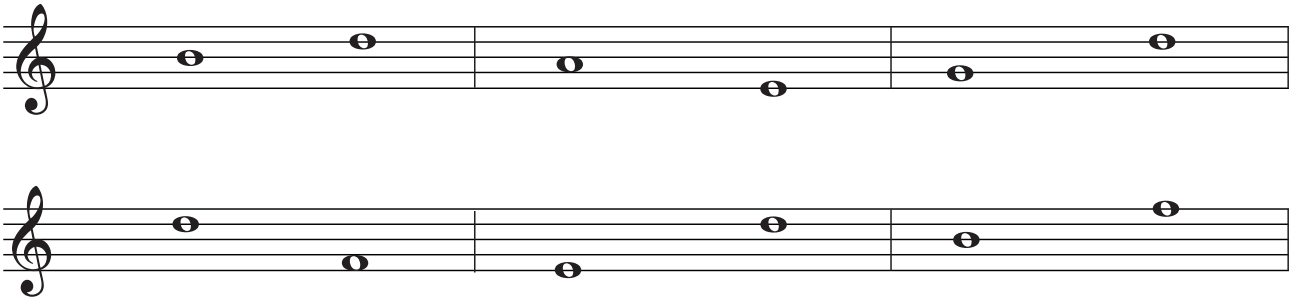

Intervals:

3. Completar el compàs $\frac{4}{4}$ amb 8 i 12 figures:

4.

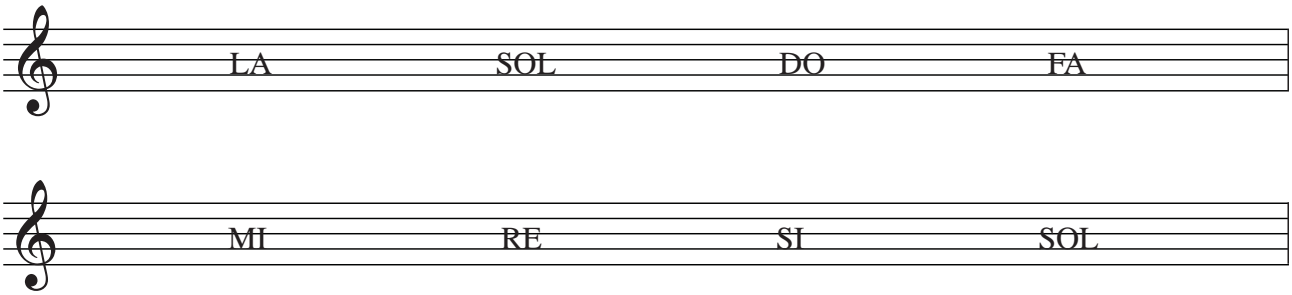

Notes addicionals superiors: